Name _____ **DAY #4**

SUPER REVIEW

Write the letters that complete each picture name. Then trace the whole word.

1 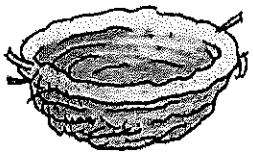

nest

2 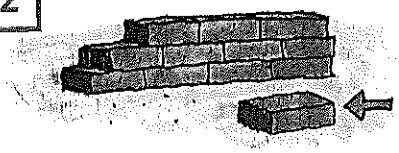

ick

3 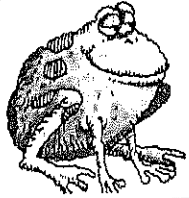

4 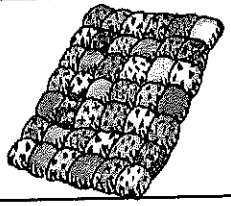

quil

5 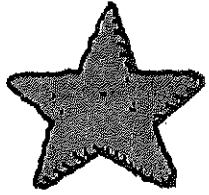

ar

6 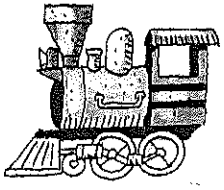

7 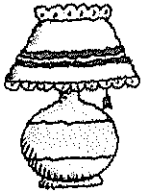

la

8 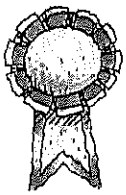

ze

9 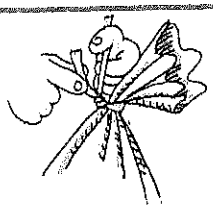

st

10 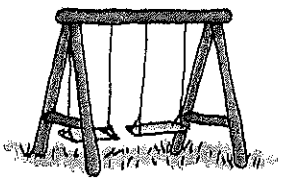

ing

11 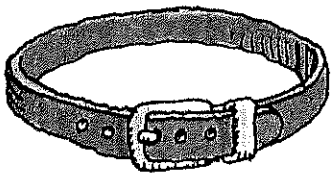

be

12 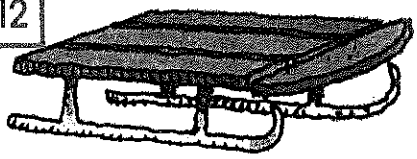

Harcourt Brace School Publishers

Name _____ Skill: Forming Sentences

Every sentence has a beginning and an end.

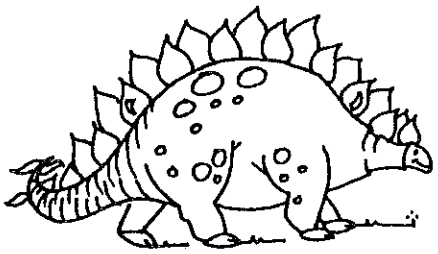

Match the beginnings and endings to make five sentences.

Show me how	some cake.
It is time	are big.
Some dinosaurs	to go home.
You may have	is red.
The color of fire	to ride a bike.

1. _____

2. _____

3. _____

4. _____

5. _____

©1996 Kelley Wingate Publications

Big Rock Pond

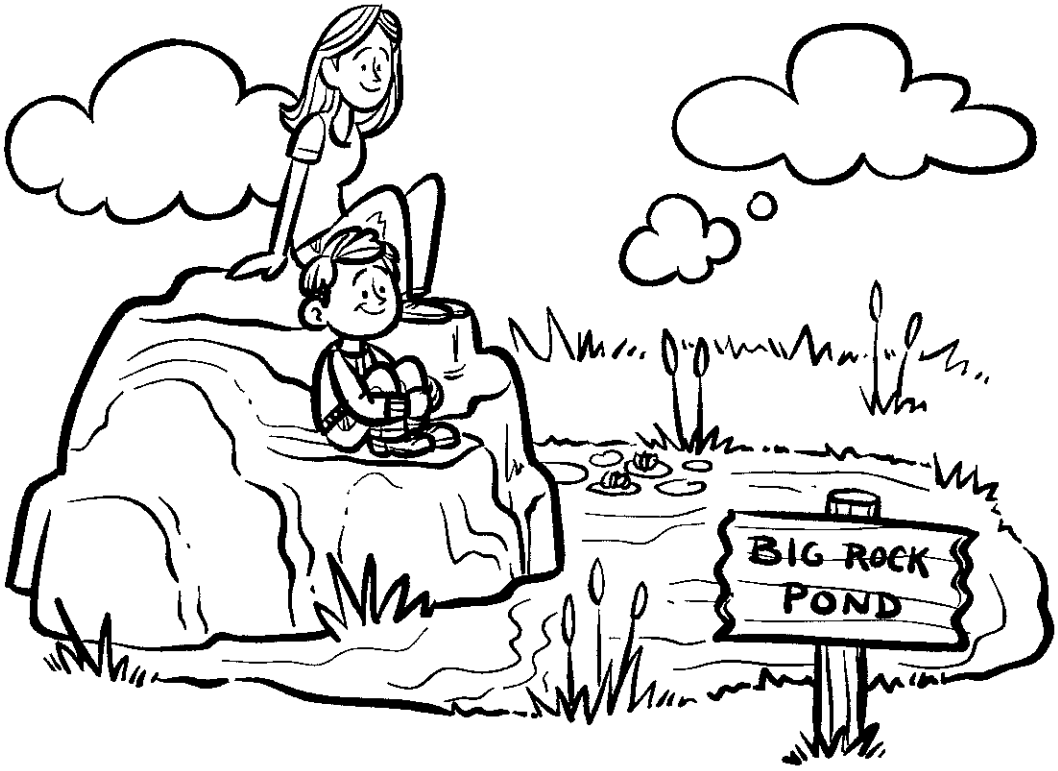

This is a pond.
We can see a lot!

Copyright © The McGraw-Hill Companies, Inc.

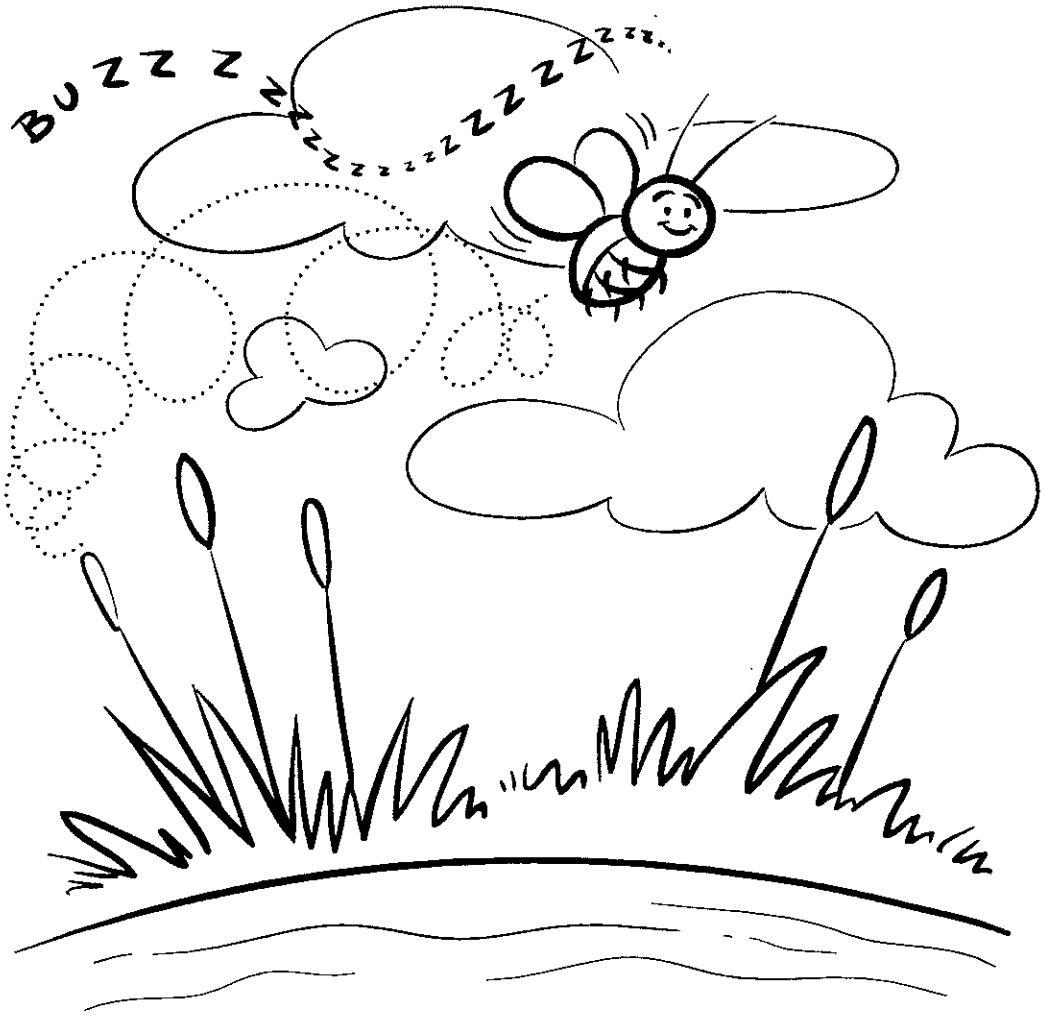
BUZZ Z ZZZ

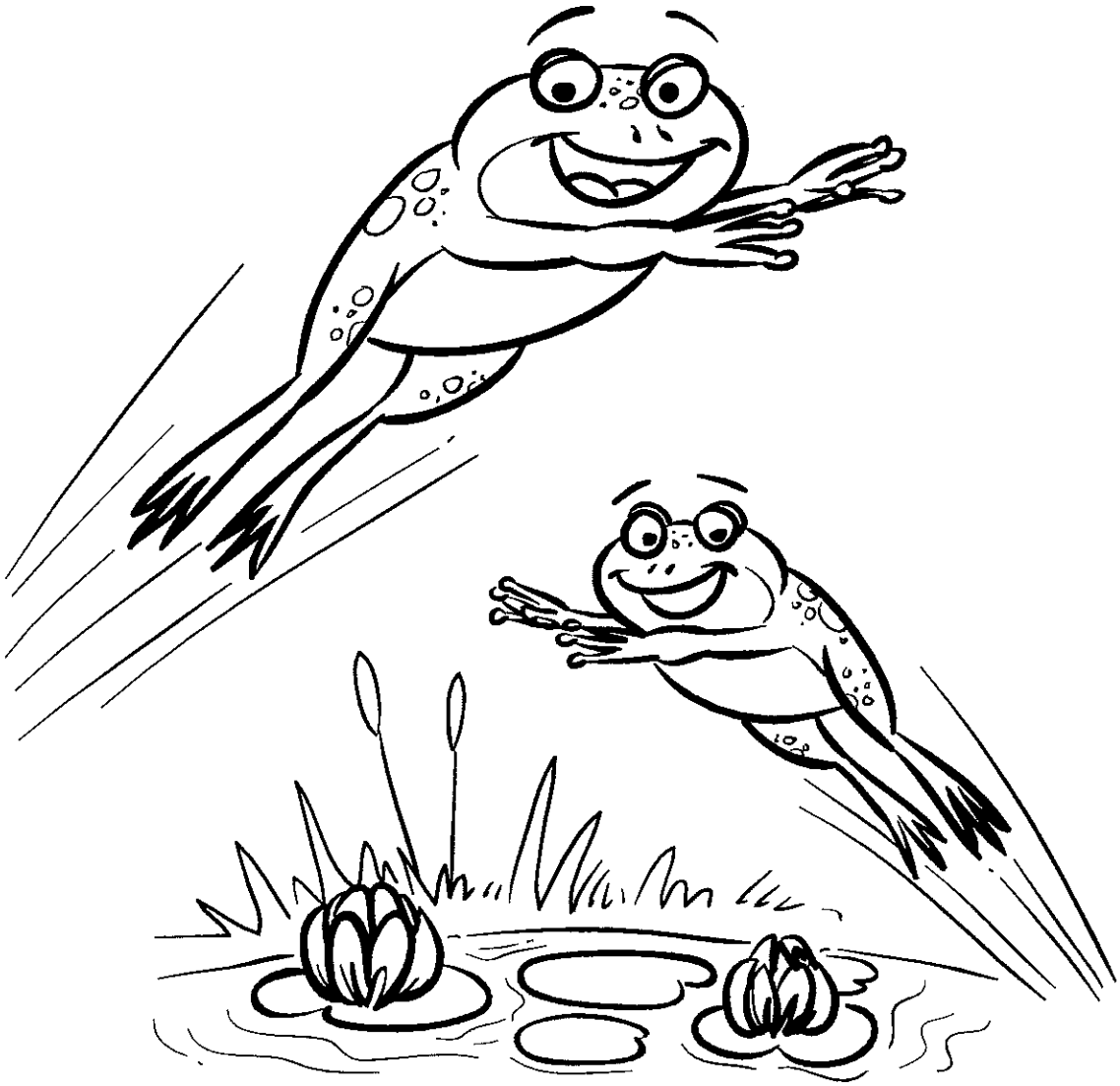

Two frogs can jump.

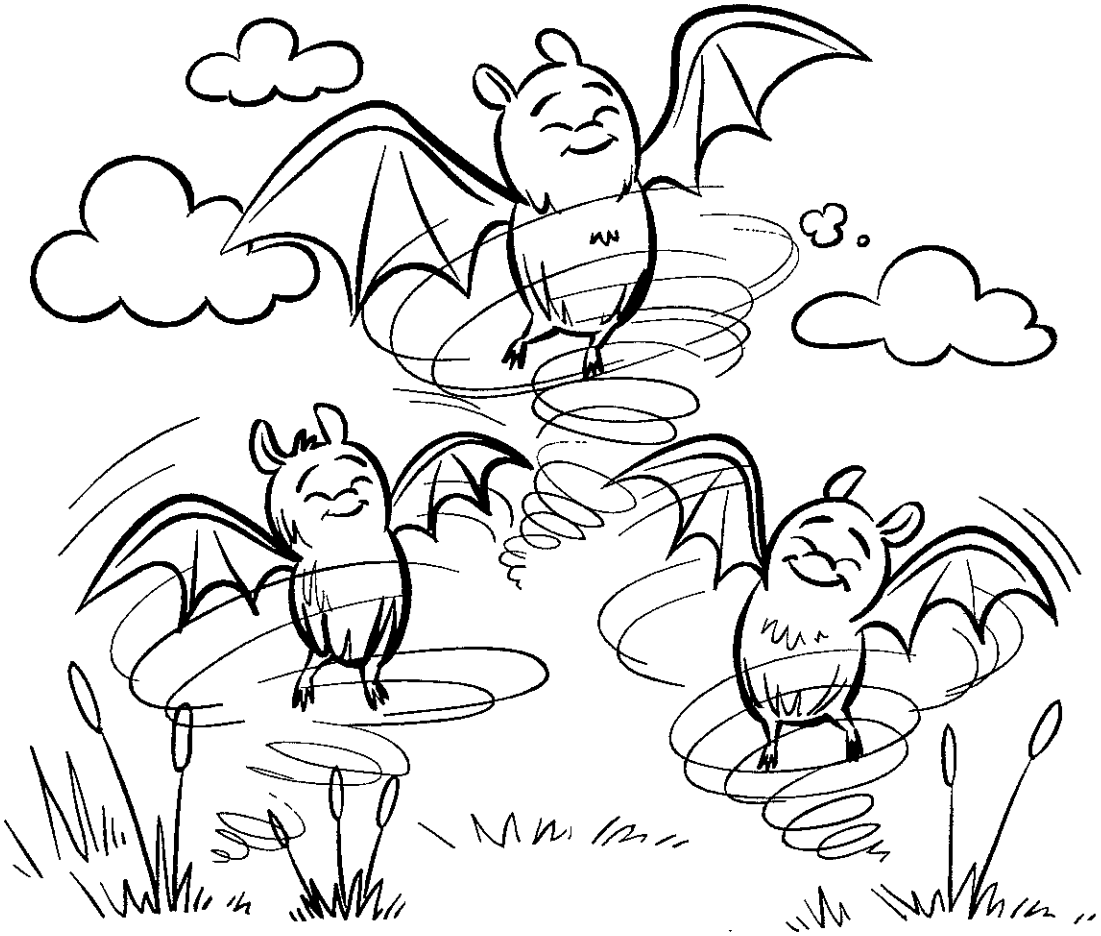

Three bats can spin!

Name _____

Reread "Big Rock Pond." Read the main topic on the chart. Write a key detail to tell more about the topic. Use words from the box.

buzz jump spin

Topic: Things live at the pond.		
Key Detail: Bugs _____ _____.	**Key Detail:** Frogs _____ _____.	**Key Detail:** Bats _____ _____.

Copyright © The McGraw-Hill Companies, Inc.

Name _____

Adding Ten and Adding One

36 + 10 = ☐

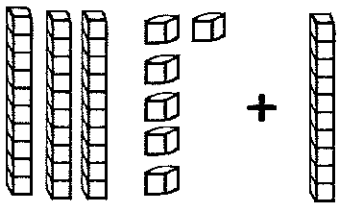

13 + 1 = ☐

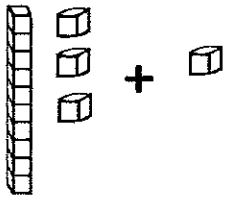

52 + 10 = ☐

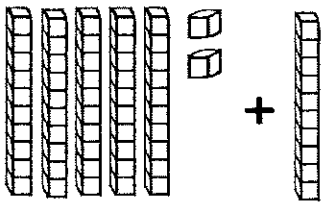

81 + 1 = ☐

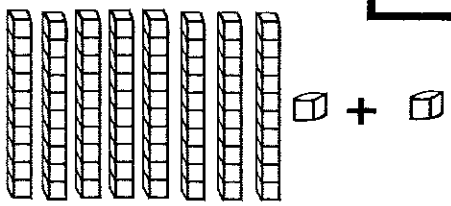

49 + 1 = ☐

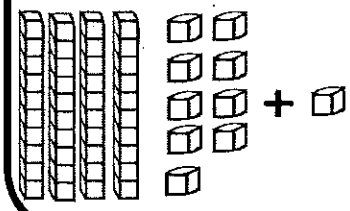

80 + 10 = ☐

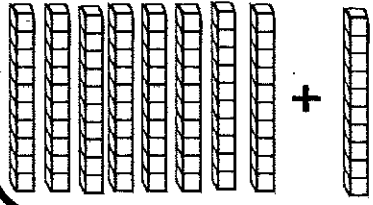

65 + 10 = ☐

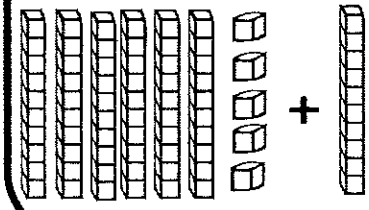

78 + 1 = ☐

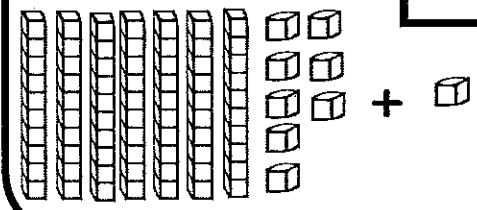

www.firstgradeshenanigans.blogspot.com

Name _____

Adding Ten and Adding One

25 + 10 = ☐

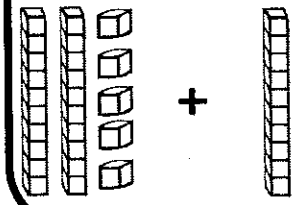

22 + 1 = ☐

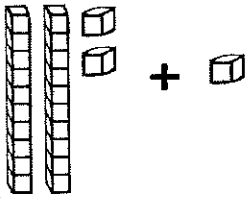

47 + 10 = ☐

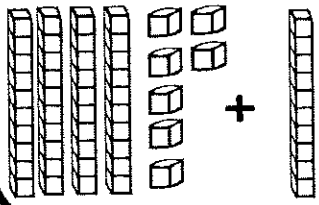

33 + 10 = ☐

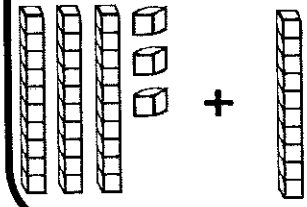

54 + 1 = ☐

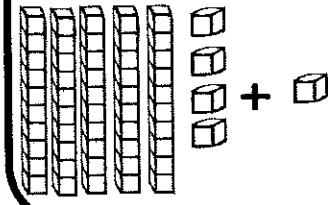

17 + 1 = ☐

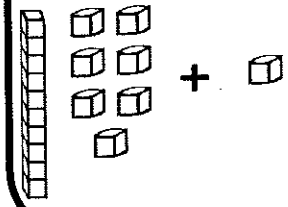

69 + 10 = ☐

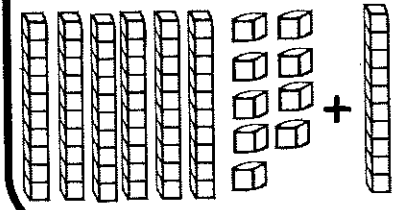

76 + 1 = ☐

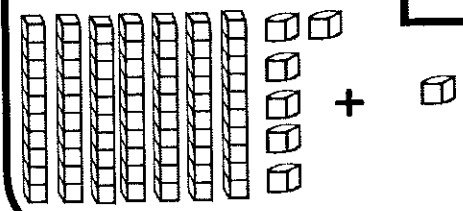

www.firstgradeshenanigans.blogspot.com

Name: _____

2-Digit Addition

a. 18 + 10 = _____	**b.** 25 + 4 = _____	**c.** 36 + 31 = _____
d. 22 + 73 = _____	**e.** 57 + 42 = _____	**f.** 19 + 40 = _____
g. 86 + 70 = _____	**h.** 93 + 5 = _____	**i.** 62 + 14 = _____

Name: _____ Date: _____

Snowy Tens

Directions

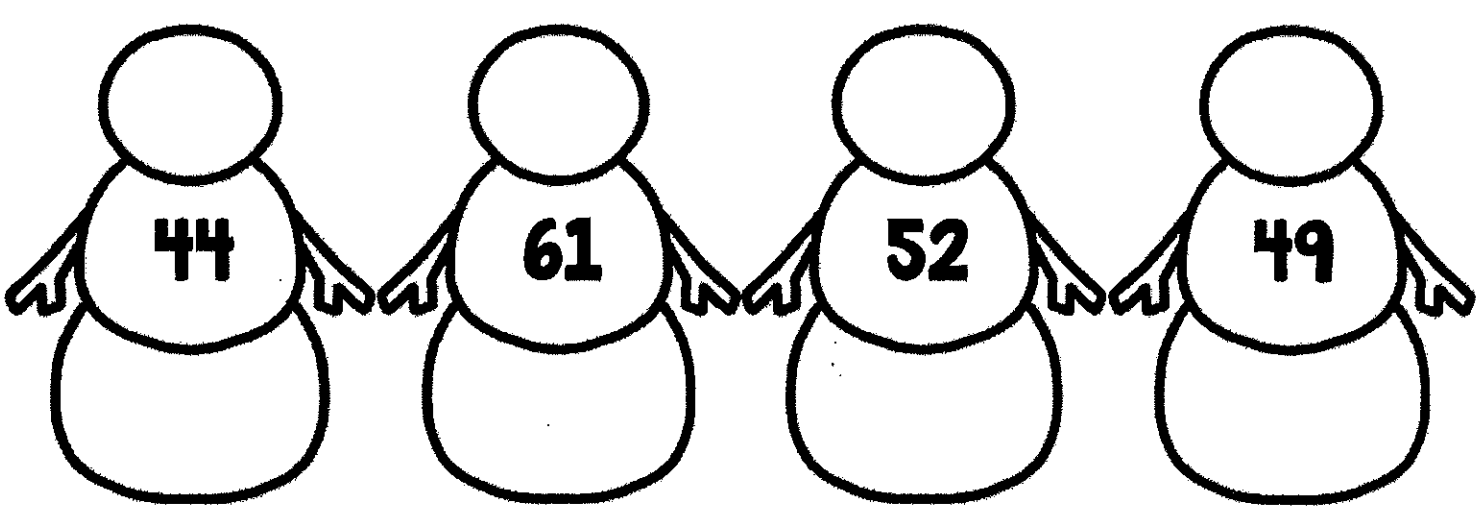

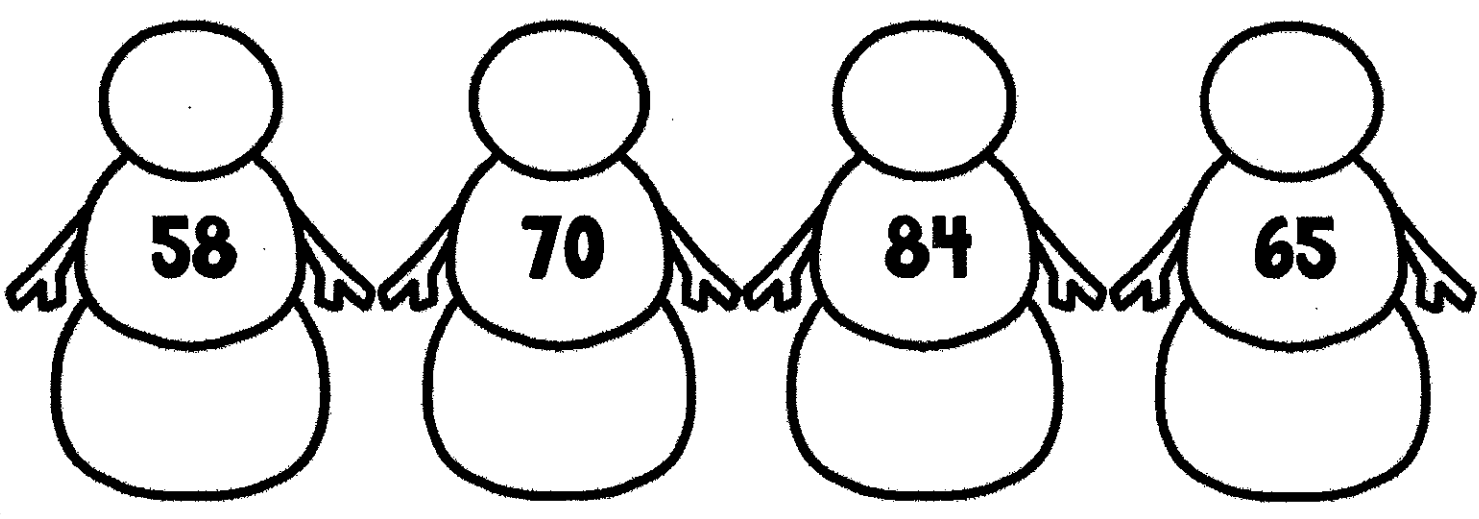

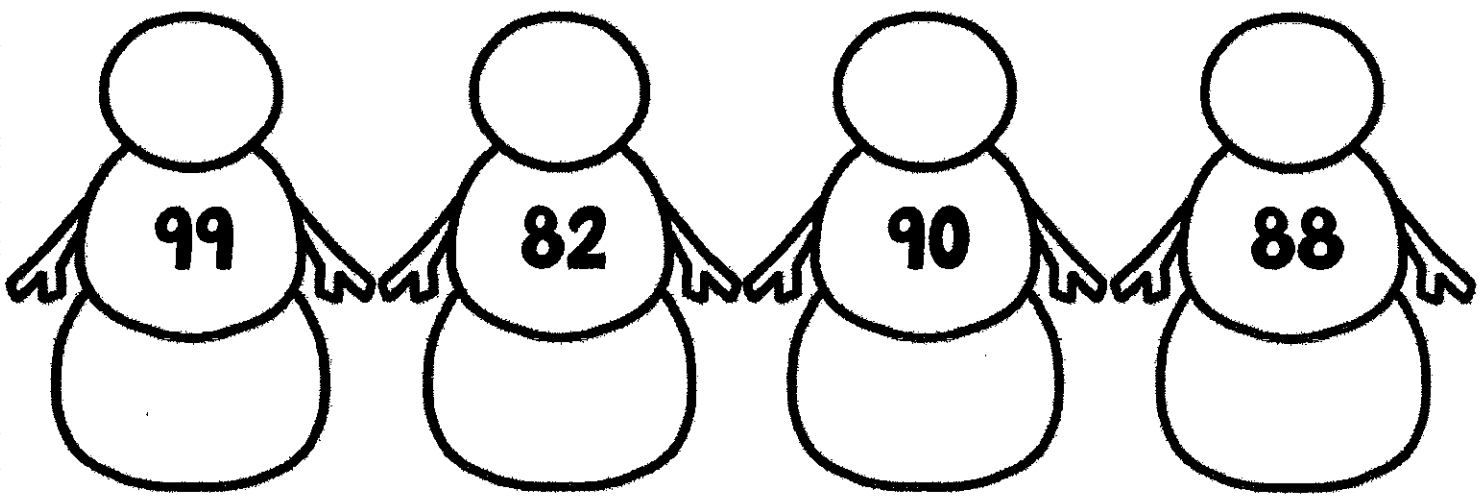

Write the number that is 10 more and 10 less than the given number.

1.NBT.5 Given a two-digit number, mentally find 10 more or 10 less than the number.